ATELIER DE GÉOMÉTRIE

J'apprends à reconnaitre des polygones (1)

Consigne : Mets une pince à linge uniquement sur les polygones.

Aide :

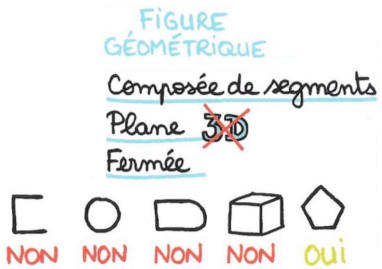

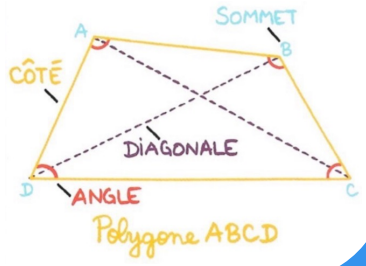

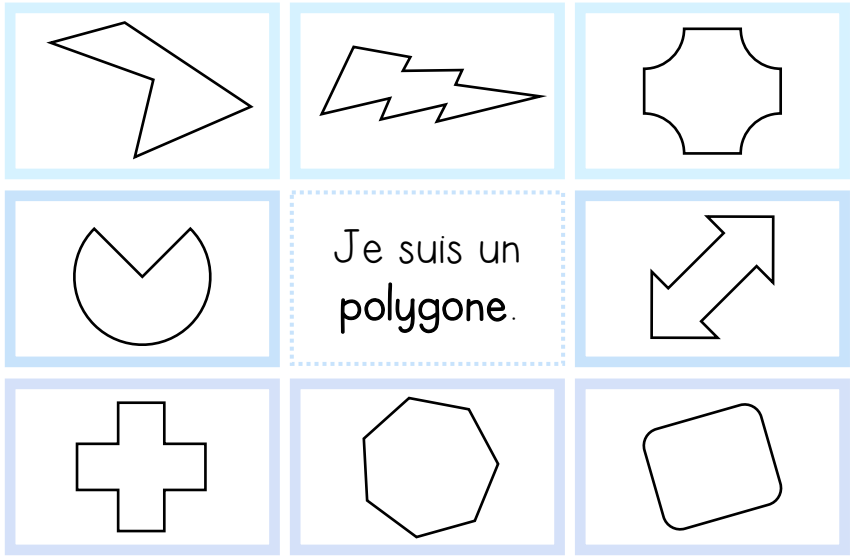

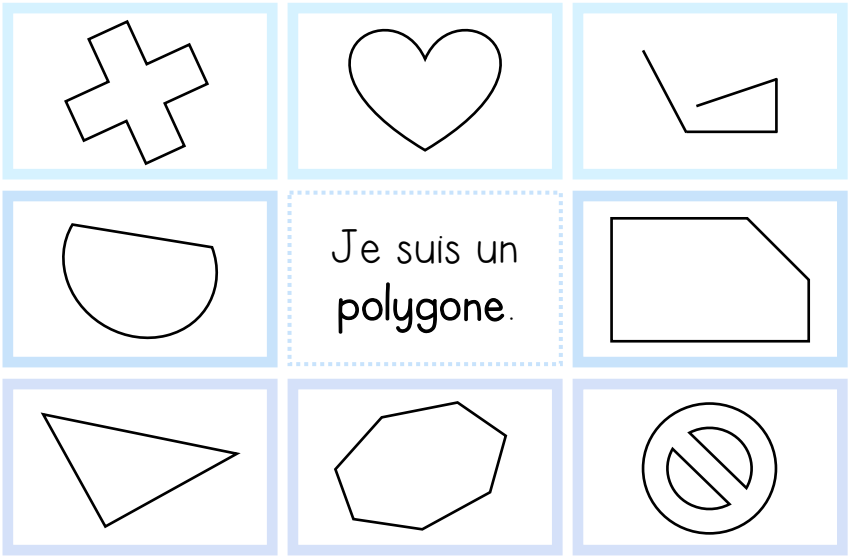

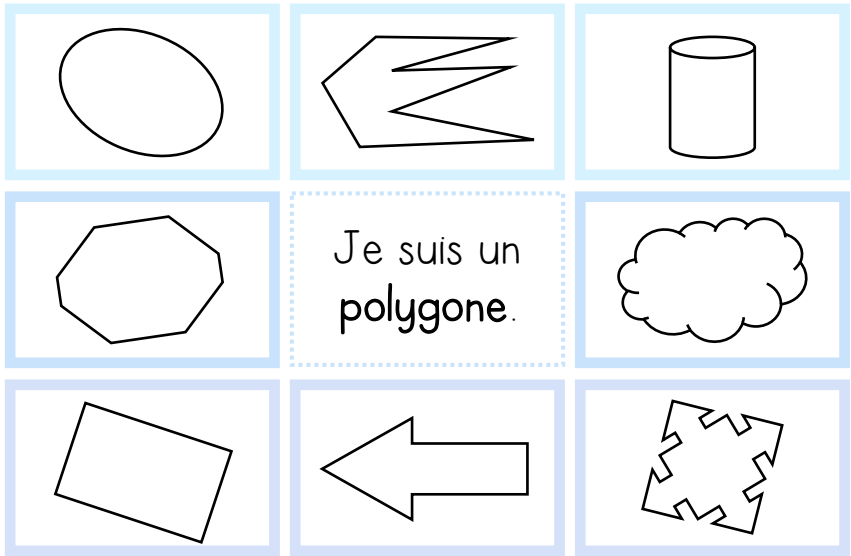

@monpetitbazardeprof

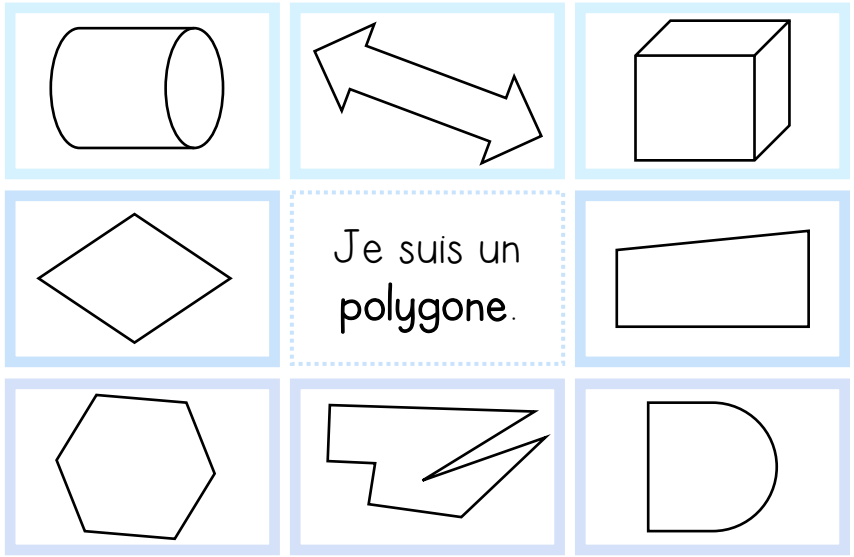

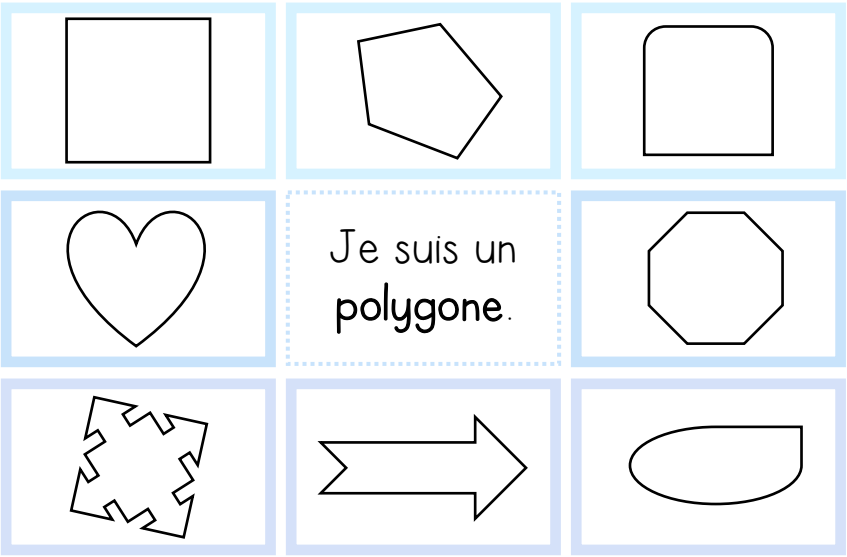

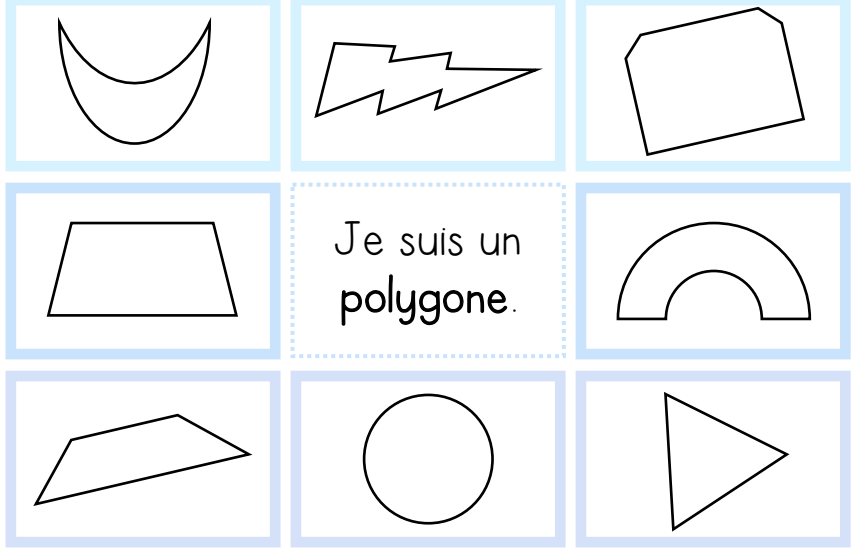

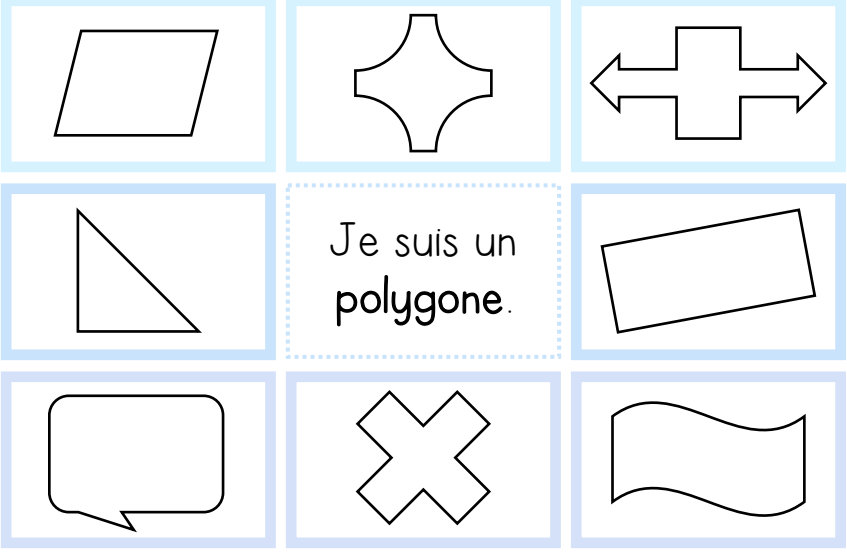

@monpetitbazardeprof

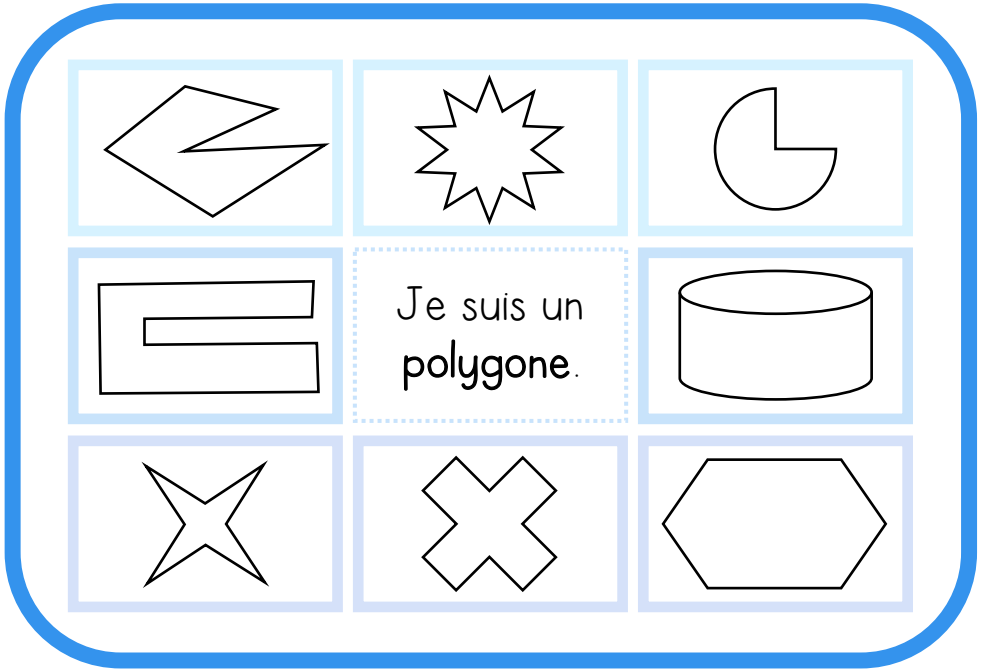

@monpetitbazardeprof